Övningsblad 3.7 B

Area av rektanglar och parallellogrammer

Mät och beräkna figurens area.

1 a)

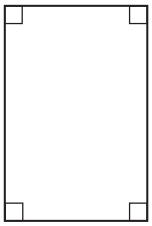

A = _____

b)

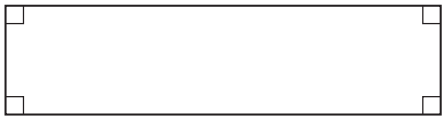

A = _____

2 a)

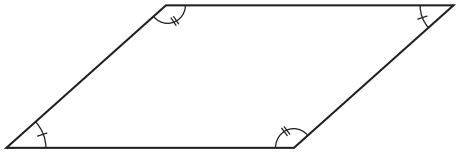

A = _____

b)

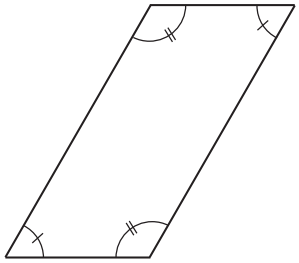

A = _____

3 Rita två olika rektanglar med arean 12 cm^2.

4 Rita två olika parallellogrammer med arean 18 cm².

5 Mät och beräkna figurernas areor.

a)

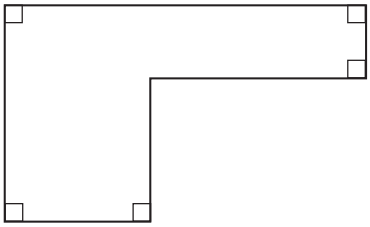

A = _____

b)

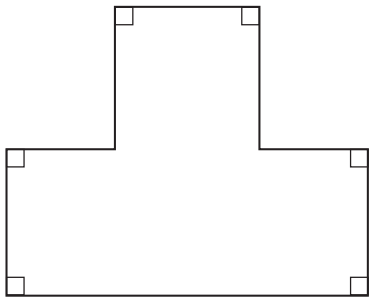

A = _____

6

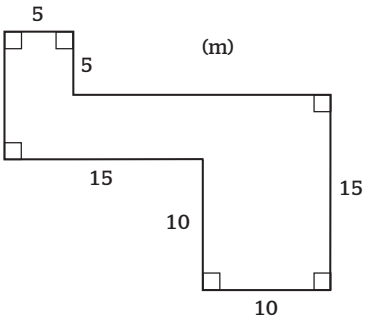

Beräkna figurens omkrets och area.

O = _____

A = _____

7

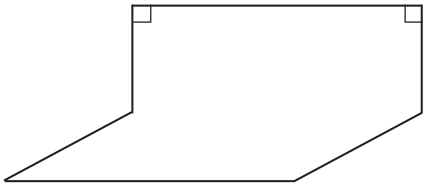

Mät och beräkna figurens omkrets och area.

O = _____

A = _____